Che ore sono?

Leggi l'orario indicato e disegna le lancette sugli orologi.

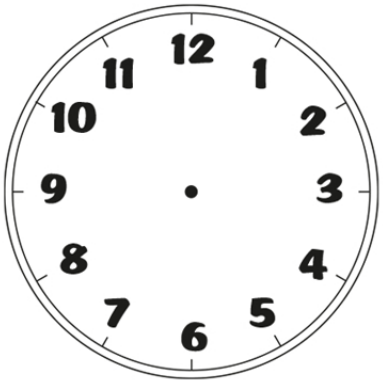

12 e 20

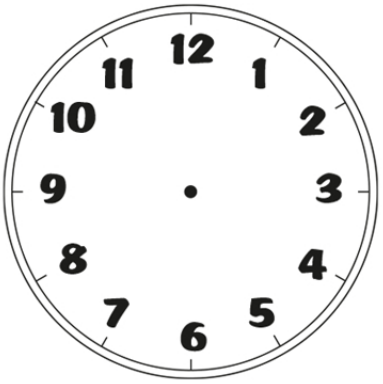

5 e 15

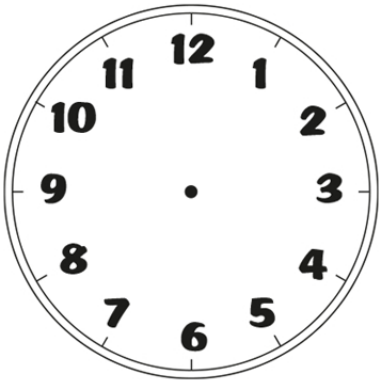

1 e 45

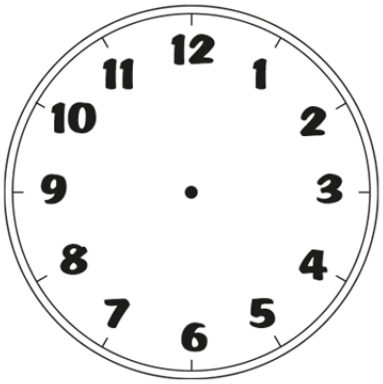

10 e 50

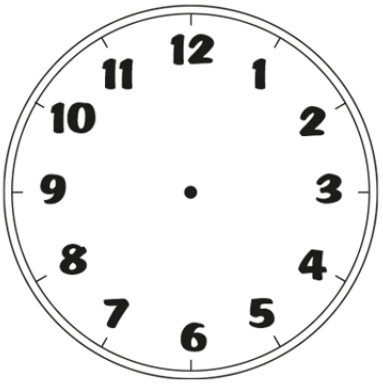

11 e 10

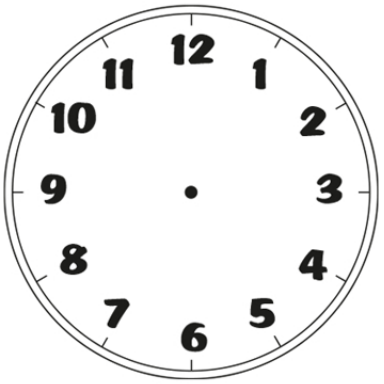

3 e 50

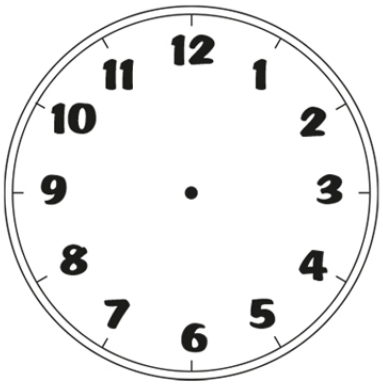

4 e 35

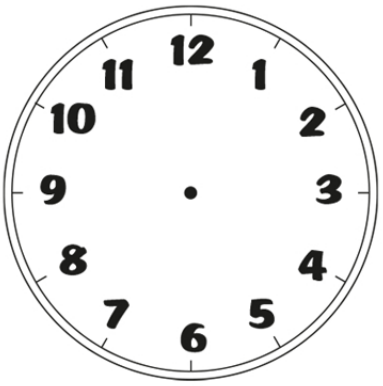

8 e 20

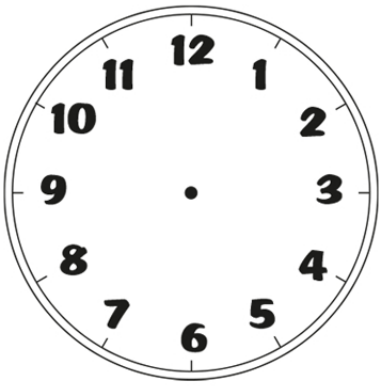

7 e 55

Copyright © fantavolando.it