Copyright © fantavolando.it

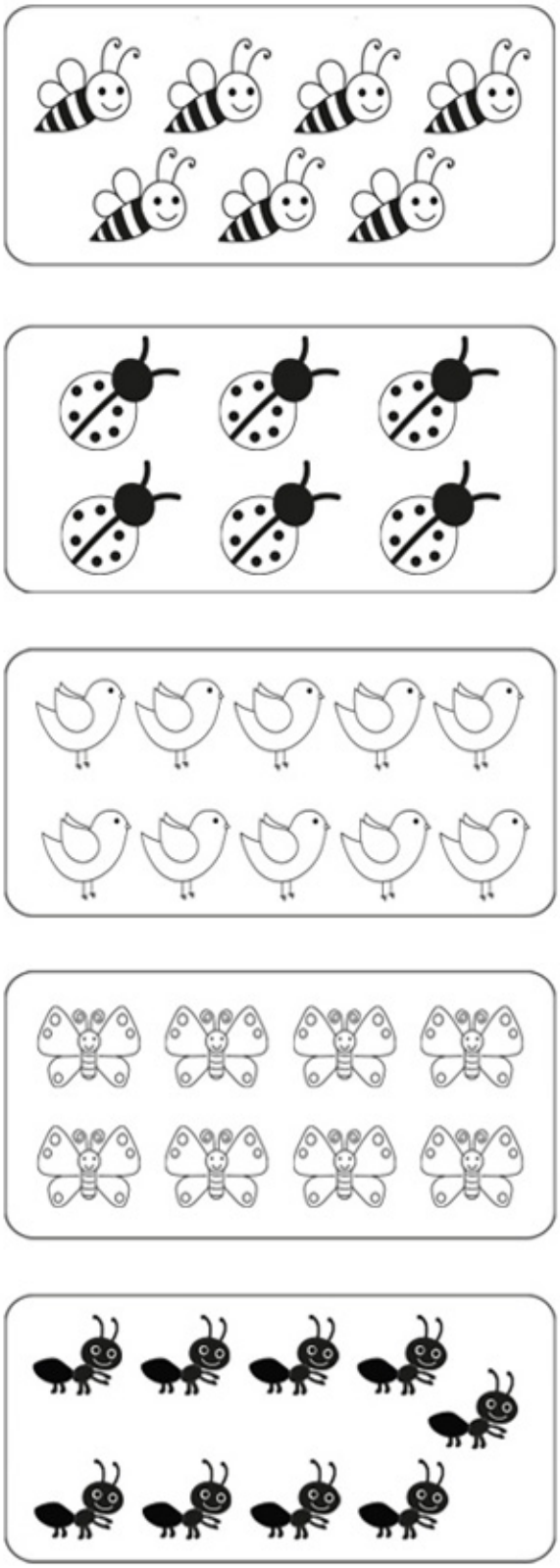

6

7

8

9

10

CONTA GLI ELEMENTI DI OGNI INSIEME E COLLEGALI AL NUMERO CORRISPONDENTE.